Question 1

1 Refer to Source A.

What was the change (1987–1997) in the percentage of the Top 200 companies in Auckland that were New Zealand-owned?

(A) 18%

(B) 22%

(C) 32%

(D) 42%

Choice	Band 1/2	Band 2/3	Band 3/4	Band 4/5	Band 5/6
A	35.1	32	39.3	38	39.8
B	40.4	28.4	26.3	21.9	14.2
C	7	25.8	23.6	34.9	41.6
D	17.5	13.3	10.1	5.2	4.4
N	0	0.4	0.7	0	0

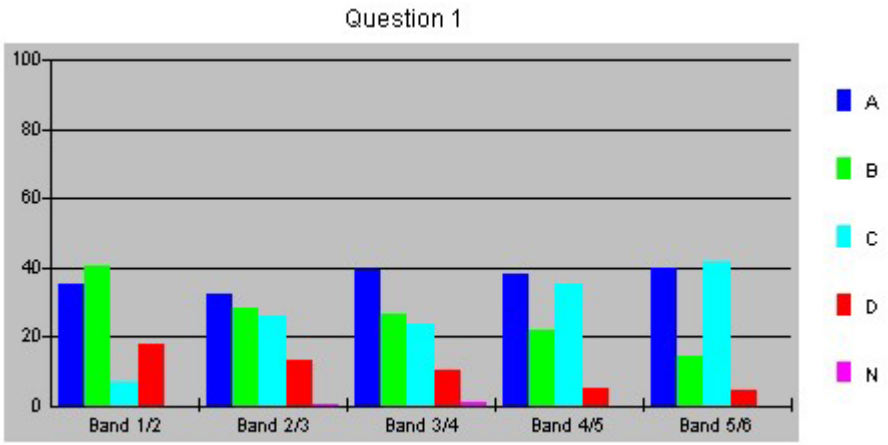

The table and graph show, for the groups of students whose marks in the examination corresponded to the borderline between two bands, what percentages of each group selected the responses A, B, C and D. N is used to identify: No valid response.

BOARD OF STUDIES
NEW SOUTH WALES

2001 HIGHER SCHOOL CERTIFICATE EXAMINATION

Geography
Stimulus Booklet

NEW ZEALAND

Source A — The Top 200 Companies, 1987 and 1997

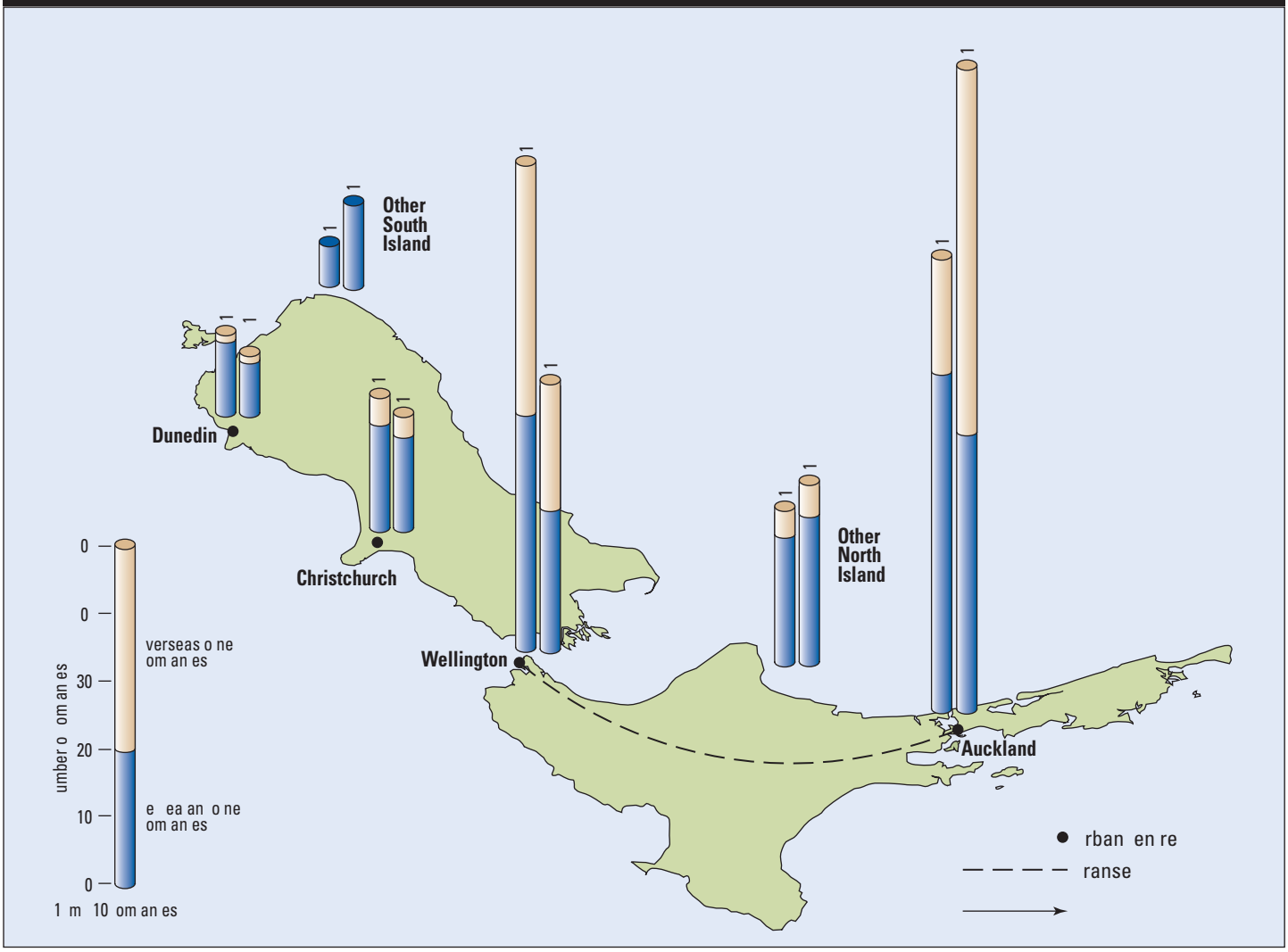

Source B — Full-time Employment by Industry, 1996

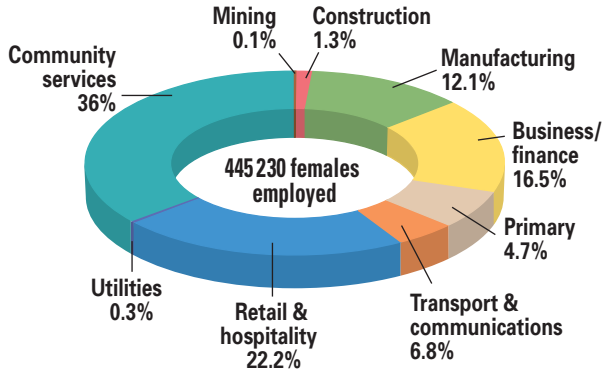

FEMALE

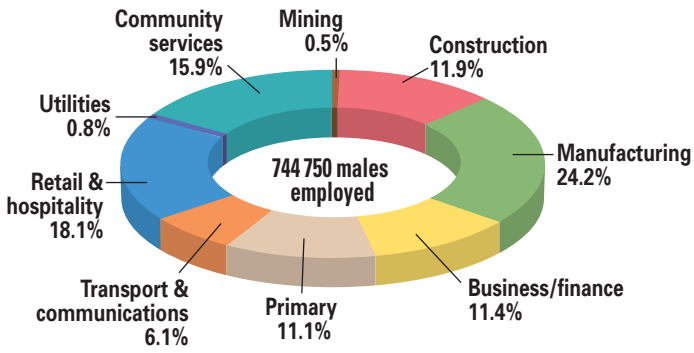

MALE