Question 7

7 Refer to Sources F and H.

What direction was the photographer facing when the photograph in Source H was taken from the lookout at AR 8737?

(A) NW

(B) SW

(C) SE

(D) NE

Choice	Band 1/2	Band 2/3	Band 3/4	Band 4/5	Band 5/6
A	19.3	8.4	5.7	4	0.9
B	17.5	14.7	9.6	8.1	8
C	42.1	62.7	75.2	81.3	89.4
D	21.1	14.2	9.6	6.6	1.8
N	0	0	0	0	0

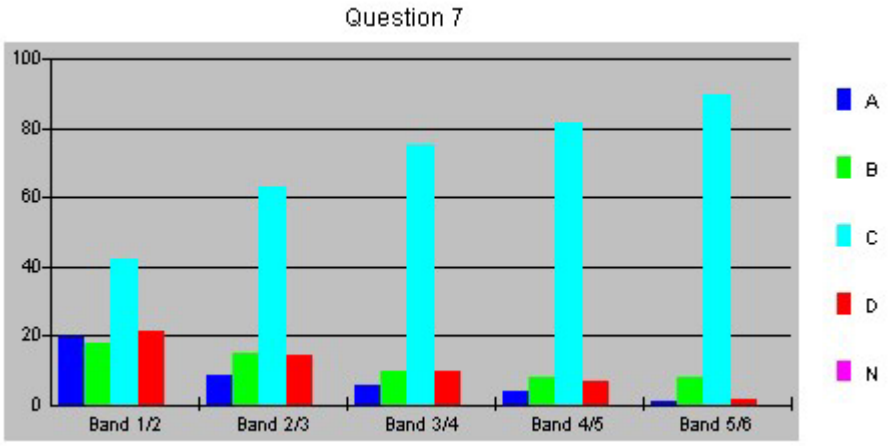

The table and graph show, for the groups of students whose marks in the examination corresponded to the borderline between two bands, what percentages of each group selected the responses A, B, C and D. N is used to identify: No valid response.

Source C — Index of Deprivation, Christchurch City by Meshblock 1996 Census

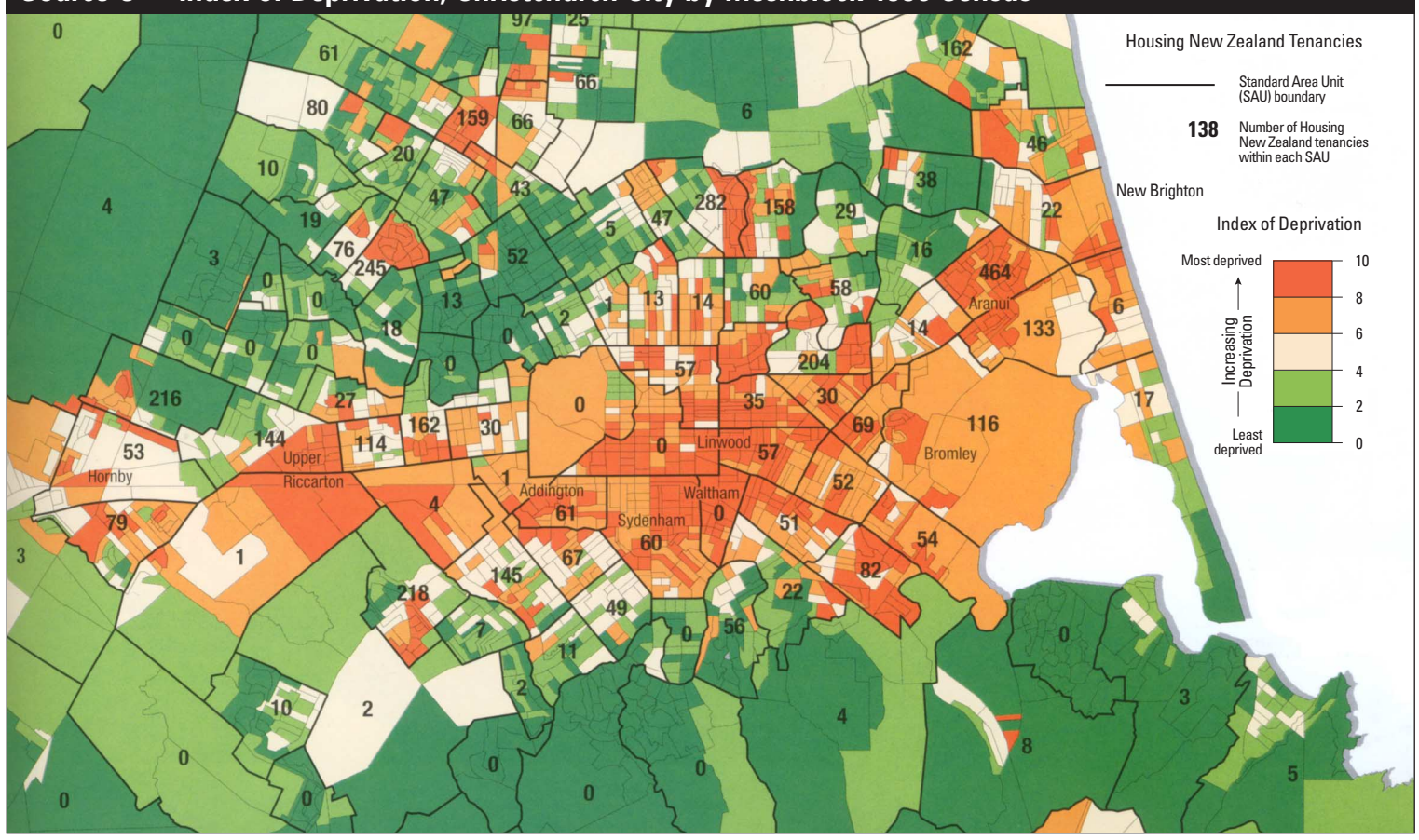

Source D — Deprivation

The Christchurch Urban Area demonstrates a clear geographical spread based on the Index of Deprivation (IOD).

Deprivation is the state of being worse off than the society in which one lives. The IOD is based on:

- access to telephone
- income from government benefits
- unemployment
- income level
- access to a motor vehicle
- single parent families
- low qualifications
- level of house ownership
- living space

Source E — Cartogram

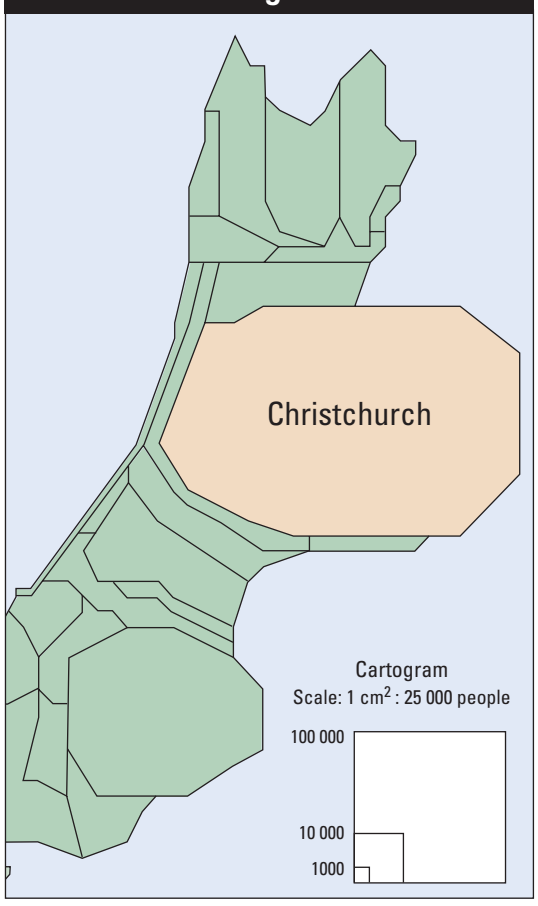

Source F — Topographic Map – Christchurch

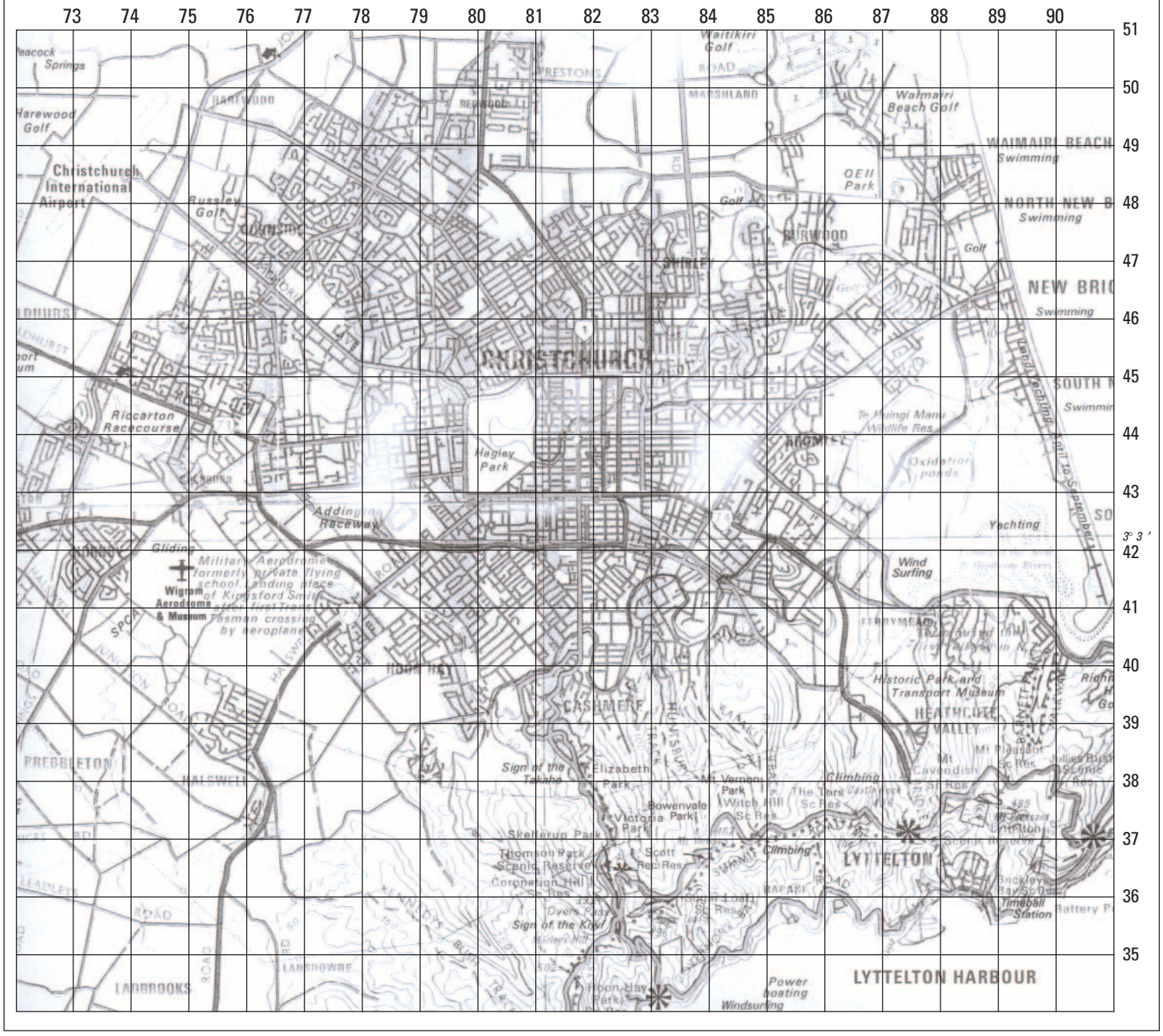

KEY for Source F

- National State Highway
- Provincial State Highway
- Roads: sealed
- unsealed
- Foot track
- Walkways
- Forested areas: Plantation / Bush
- Swamp
- Mud flat
- Sandy beach
- Lighthouse, Beacon
- Hotel (accommodation)
- Camping ground
- Picnic area
- Maori Pa site
- Lookout point
- Railway line, station

Scale 1 : 100 000

Contour interval 50 m

0 — 2 km

Source G — Synoptic Chart and Satellite Image for 2 December 2000

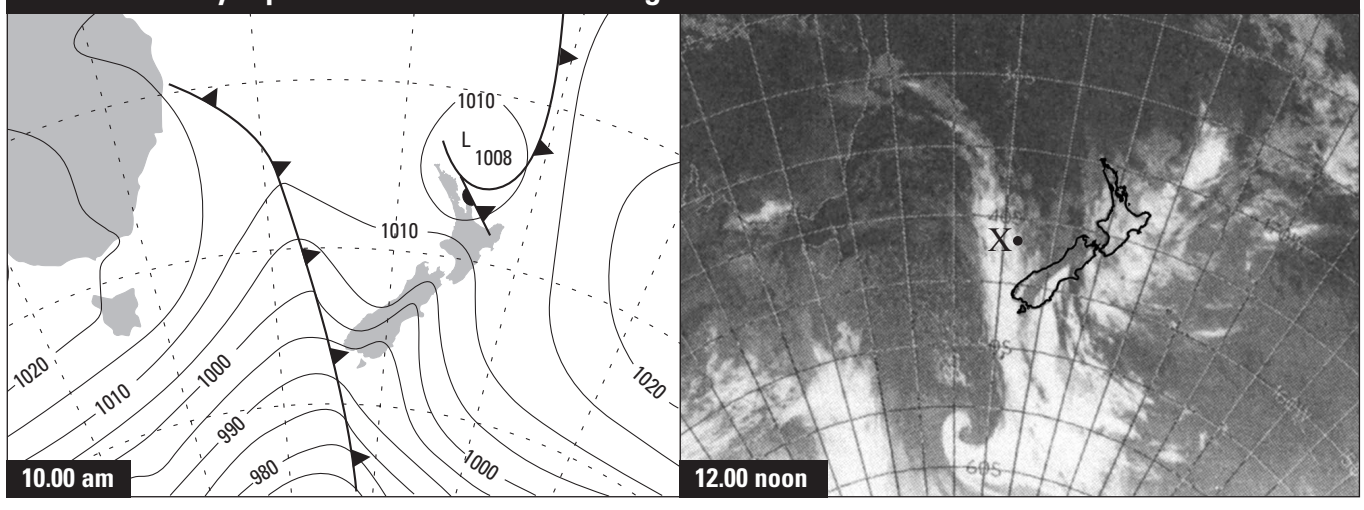

Source H — Lyttelton Harbour

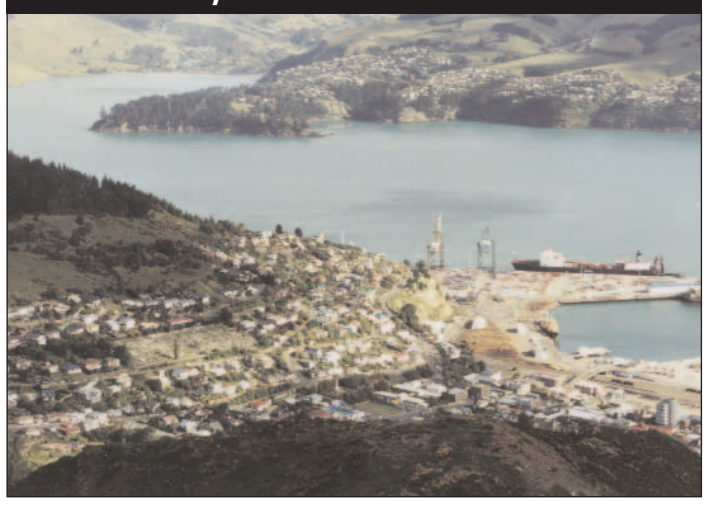