Section II (continued)

Question 19 (7 marks)

(a) Why is it recommended that the earth lead be removed first and replaced last when disconnecting or connecting an automotive battery? **1**

So you dont shot curcuit it and to prevent any sparks that may cause the battery to expload

(b) What does CCA refer to in an automotive battery? **1**

Cold cranking Amps how much draw the battery can give.

Question 19 continues on page 14

Question 19 (continued)

(c)

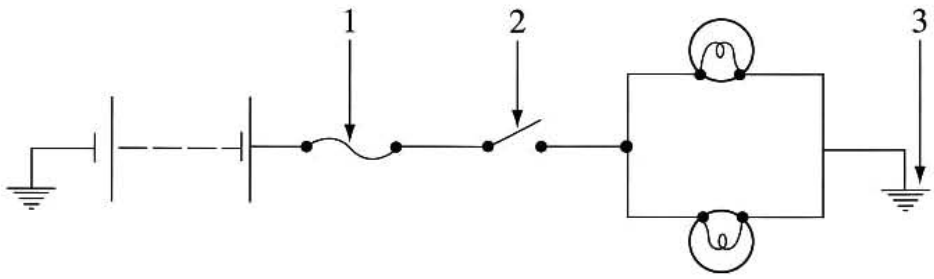

This diagram shows some components in an electrical circuit. **3**

Complete the table naming and describing the function of each numbered component.

Component	Name	Function
1	fuse	to prevent to much current flow
2	Open Switch	to open and close the circuit.
3		

(d)

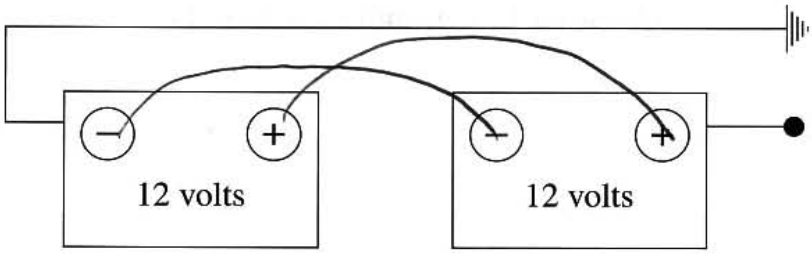

In the diagram below, draw lines to show how to connect the terminals to increase battery output voltage to 24 volts. **1**

(e)

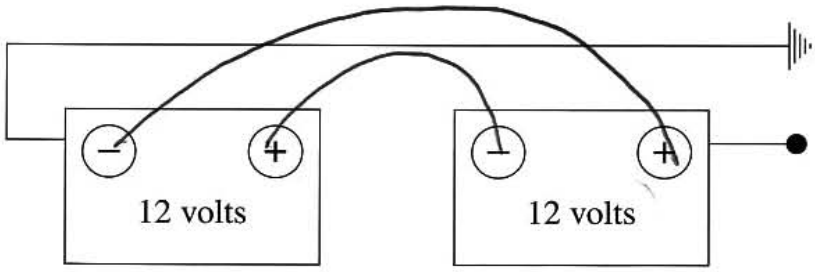

In the diagram below, draw lines to show how to connect the terminals to maintain battery output voltage at 12 volts. **1**

End of Question 19